Vernal Pool Cross-Section Worksheet

Name:_____

Directions: Draw a horizontal line to show where the water table (water surface) could be during each phase. (There may be more than one correct line.) Fill in the season for each phase.

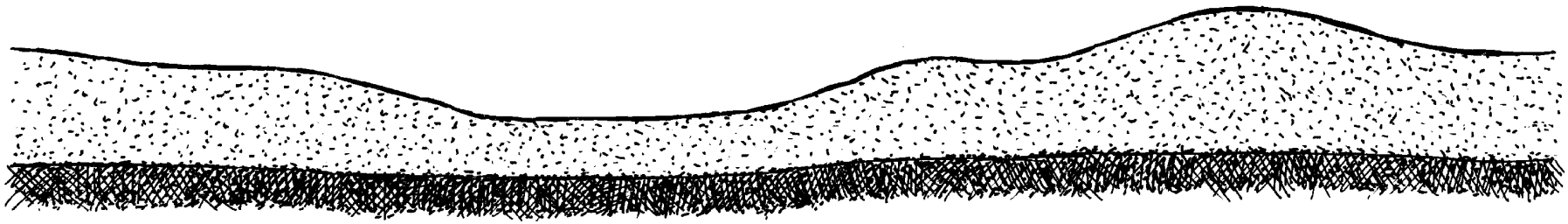

Wet Phase **Season:** _____

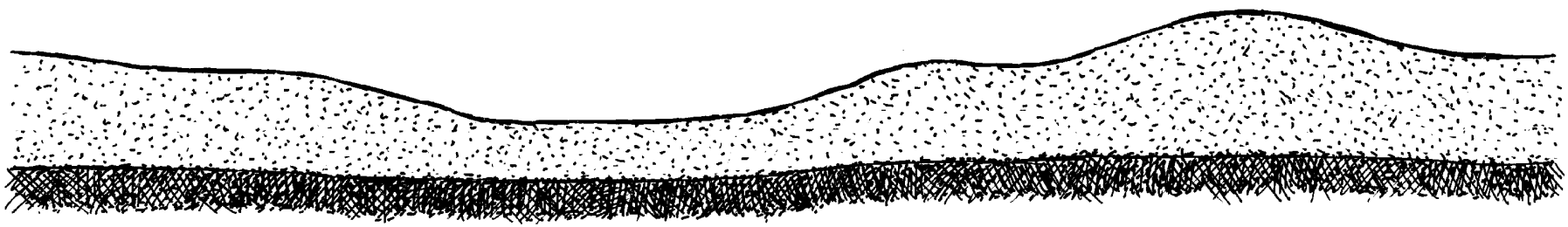

Flowering Phase **Season:** _____

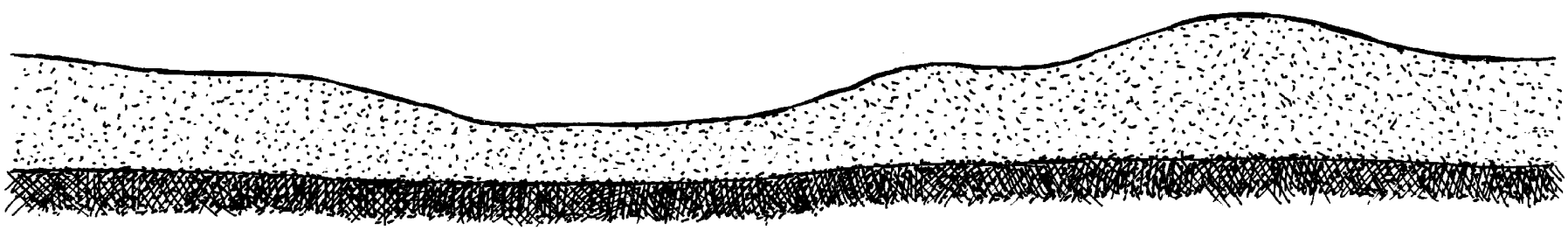

Dry Phase **Seasons:** _____ **&** _____

© Splash